Name: _____

Mr. Thompson, our mailman, brought us three letters Monday. On Tuesday he brought us one letter and four packages. On Wednesday he brought us five letters. On Thursday he brought us one package. On Friday he brought us six letters. On Saturday he brought us three letters. How many letters in all did Mr. Thompson bring us this week?

There are 64 students in third grade. There are 20 students in Miss Bell's class. There are 20 students in Mr. Edison's class. The rest of the students are in Ms. Lovell's class. How many more students are there in Ms. Lovell's class than Miss Bell's class?

4 + 3 - 2 + 3

$$\begin{array}{r} 77 \\ +\ 7 \\ \hline \end{array}$$

4 - 1 - 2 + 2 + 2

Connor is saving money to buy a book. The book is about elephants. He has 5 dollar bills, 14 dimes, and 46 pennies. How much money has he saved?

Rose cut seven slices of bologna into small pieces to use on crackers. She cut each slice into five small pieces. How many small pieces of bologna did she have?

Amanda made 15 cups of popcorn. She gave a third of the popcorn to her mother and father. She and her little sister shared the rest of the popcorn. How much popcorn did she give to her mother and father?

How many hours are there from 7 a.m. to 6 p.m.?

$$\begin{array}{r} 36 \\ -\ 5 \\ \hline \end{array}$$

$$\begin{array}{r} 169 \\ -\ 64 \\ \hline \end{array}$$

Name: _____

April had to walk to school every day. It took her 27 minutes to walk to school. She had to walk home every day, too. It made her so grouchy! It took her 37 minutes to walk home because she stopped to complain to everyone. How long did it take April to walk to school and back home each day?

The cafeteria workers are making sandwiches for all the students at Martin Primary School. There are fifty-nine students in kindergarten, one hundred forty-one students in first grade, one hundred fourteen students in second grade, and one hundred sixty-five students in third grade. Twelve students are absent from school today. There are a total of twenty-one teachers at the school. If the workers make one sandwich for each student at school today, how many sandwiches will they make?

5 more than 475

52, 65, 78, 91, 104, 117,

130, _____, 156, 169

5 - 4 + 1

Justin wrote his weight in word form as eighty-five and sixty-eight hundredths pounds. Write Justin's weight in expanded form and in standard form.

Connor spent 54 minutes working on a card for his grandmother on Monday. He spent 31 minutes working on the card on Tuesday. How much longer did he spend on Monday than on Tuesday?

Alex bought six bags of tortilla chips. Each bag had 101 chips in it. How many chips were there in all?

16 - 7 = ☐ 9 + 2 = ☐ 13 - 5 = ☐ 1 + 9 = ☐

Name: _____

Mr. Allen has forty-eight geese in his flock. There are twenty-three gray geese in the flock. How many are not gray geese?

Sarah collects cards with jokes on them. She had 46 cards. She gave 18 cards to April and 11 cards to Alex. How many cards does she have left?

Nathan found 85 seashells on Monday. He found 91 seashells on Tuesday. He found 84 seashells on Wednesday. On which day did he find the closest to 89 seashells?

If you know
76 + 33 = 109
Then what is 76 + 30?

Write this number:
7 thousands, 9 ones, 2 hundreds, 5 tens

3 more than 473

Thing One decided to make a birthday cake for Thing Two. He used five pounds of Mother's sugar! How many pounds of sugar would he need for four cakes?

Jason has a raft. It is 4 feet long and 2 feet wide. It is red and green. He is taking it to the beach with him. What is the area of the raft?

Each Thneed must be made by hand. If it takes two hours to make a Thneed, how many Thneeds can be knitted in 14 hours?

What number multiplied by six is eighteen?

I, K, M, O, _____, S,

U, W, Y

double 600

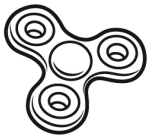

word root **duct** can mean **lead** **abduction, deductive, induct**

edHelper

Name: _____

Get a fidget spinner! Spin it.

I needed to spin _____ time(s) to finish.

$$\begin{array}{r} 23 \\ +\ 10 \\ \hline \end{array}$$

$$\begin{array}{r} 3 \\ +\ 4 \\ \hline \end{array}$$

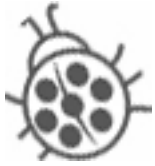

How many dots on the bug?

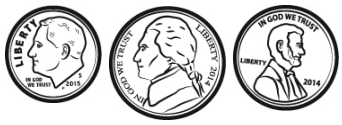

How much is this?

98, _____, _____, _____,

_____, _____, 104

$$\begin{array}{r} 19 \\ +\ 10 \\ \hline \end{array}$$

2 more than 752

How many hours are there from 8 a.m. to 5 p.m.?

6 less than 856

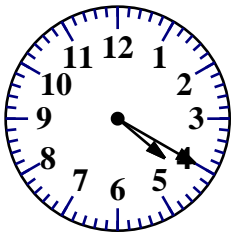

What time is it?

___:___

There were nineteen kids on the playground. Five of them came inside to read. How many kids are still on the playground?

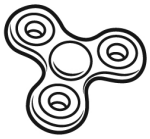

A two-digit odd number has a 6 in the tens place. The sum of the ones and tens digits is 13. What is the number?

Name: _____

Spin again.

I needed to spin _____ time(s) to finish.

$$\begin{array}{r} 15 \\ +\ 1 \\ \hline \end{array}$$

$$\begin{array}{r} 47 \\ -\ 2 \\ \hline \end{array}$$

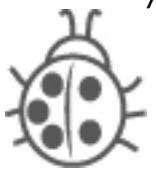

How many dots on the bug?

Amanda has nine tickets to the middle school play. She gave Wendy a ticket. She gave three tickets to Amy. How many tickets does Amanda have left?

A two-digit even number has a 3 in the tens place. The sum of the ones and tens digits is 9. What is the number?

$$\begin{array}{r} 32 \\ -\ 2 \\ \hline \end{array}$$

7, 9, 11, 13, 15, 17,

_____, 21

Write this number:
2 ones, 9 hundreds, 6 thousands, 7 tens

8 - 4 - 3 + 4

9 - 4 + 1 + 6 - 5

If you know
83 + 26 = 109
Then what is 83 + 24?

X, E, U, D, R, C, O, B,

_____, A

Name: _____

Find 2 equations hidden in each box. Good luck!

6 - 3

0

8

2

9 - 7

9 - 1

Write 2 equations: _____ _____

7 + 8

9 + 9

2 + 1

13

2 + 6

6

4 + 2

15

3 + 2

14

10

4

Write 2 equations: _____ _____

0

5 x 5

6 x 9

3 x 5

45

81

35

9 x 9

9 x 4

49

14

7 x 8

2 x 7

2 x 3

8 x 2

6 x 8

20

28

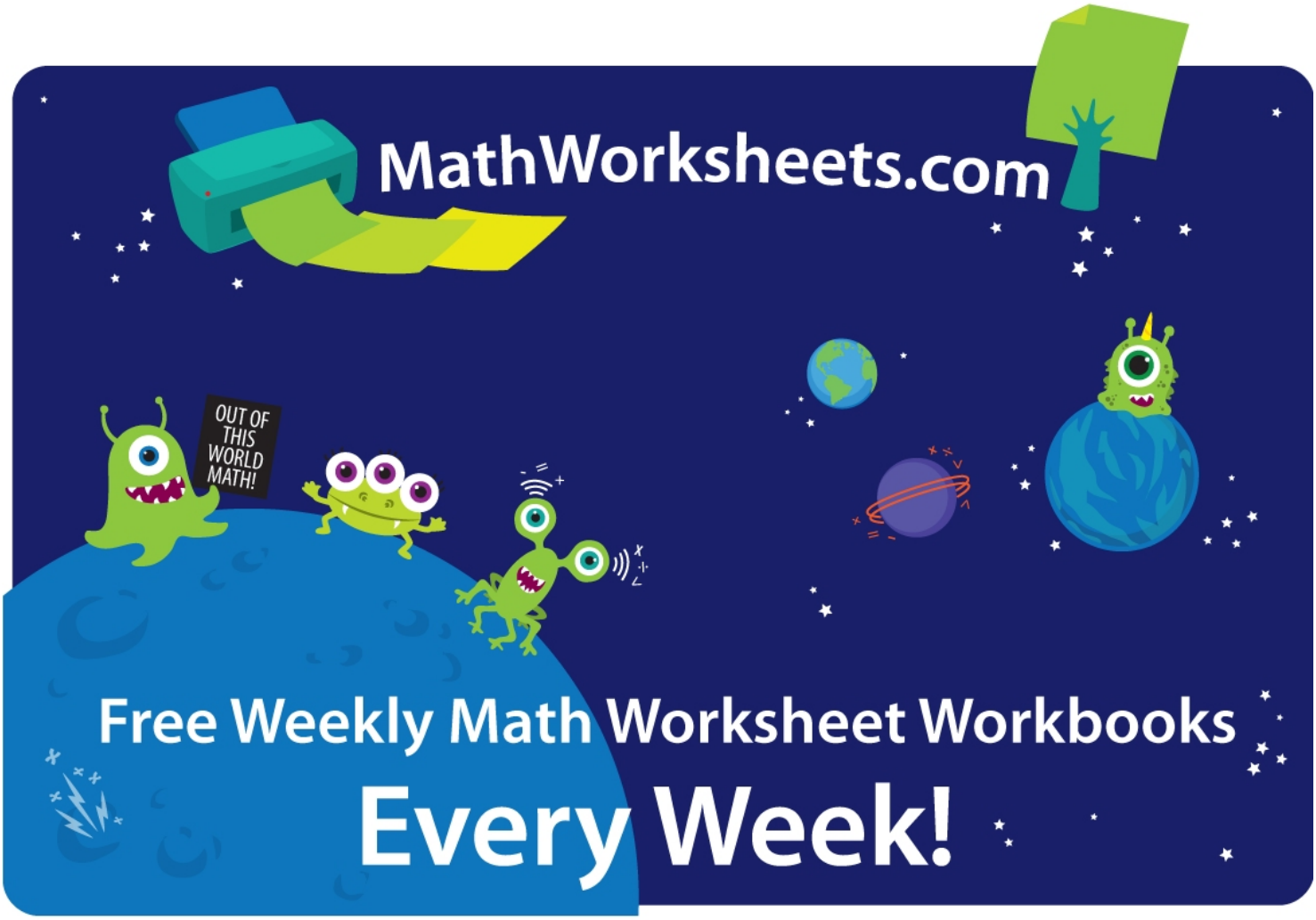

Write 2 equations: _____ _____

MathWorksheets.com
OUT OF THIS WORLD MATH!
Free Weekly Math Worksheet Workbooks
Every Week!

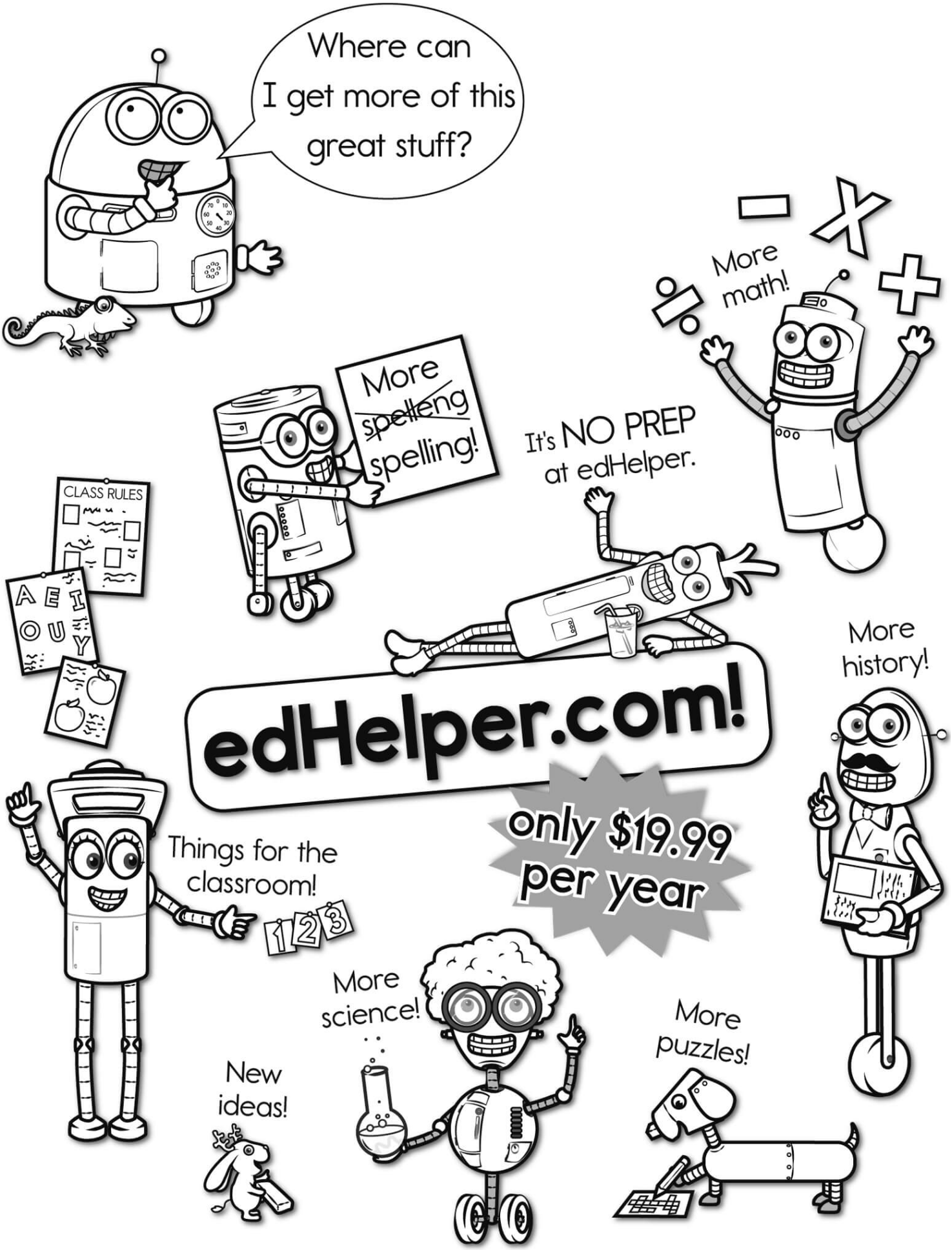
Where can I get more of this great stuff?
More math!
More spelling!
It's NO PREP at edHelper.
CLASS RULES
A E I O U Y
edHelper.com!
only $19.99 per year
More history!
Things for the classroom!
1 2 3
More science!
More puzzles!
New ideas!

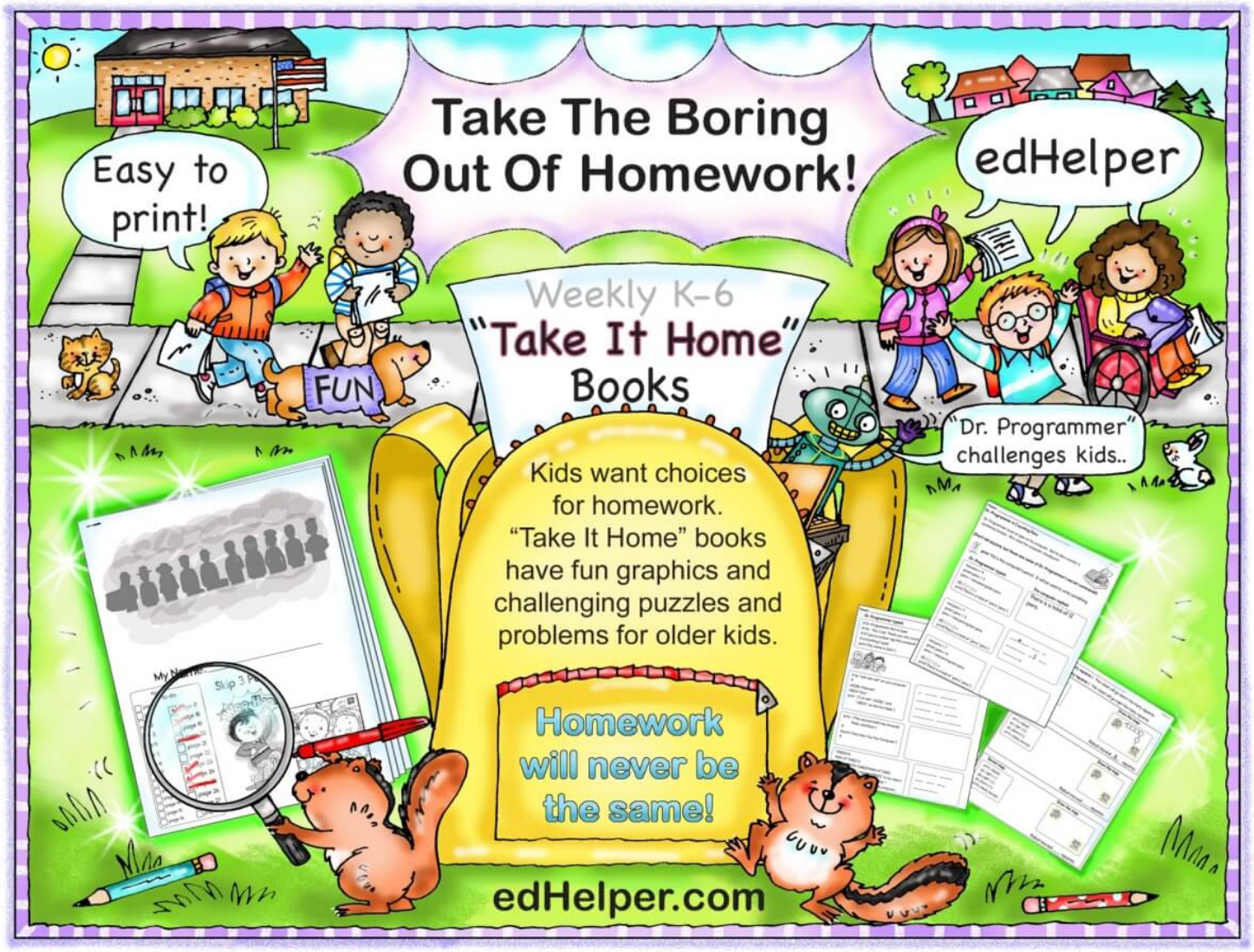
Take The Boring Out Of Homework!
Easy to print!
edHelper
Weekly K-6
"Take It Home" Books
FUN
"Dr. Programmer" challenges kids..
Kids want choices for homework. "Take It Home" books have fun graphics and challenging puzzles and problems for older kids.
Homework will never be the same!
edHelper.com